SRT-B4

1.

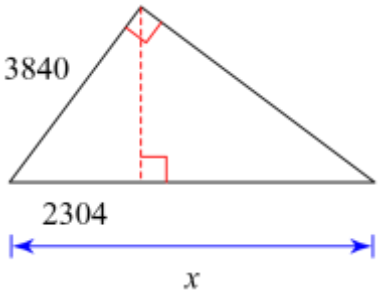

Find the value of x.

2.

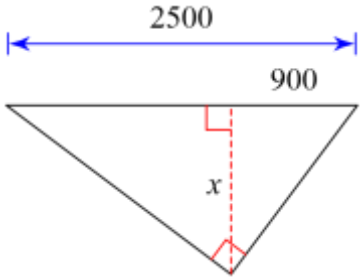

Find the value of x.

SRT-C8

3.

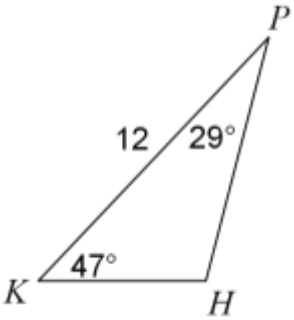

Find the length of $\overline{HP}$ to the nearest integer.

4.

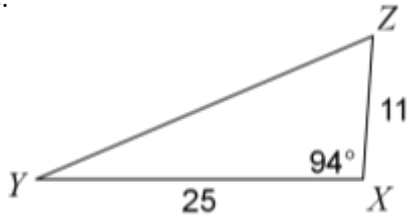

Find the measure of $\angle Y$ to the nearest degree.

5.

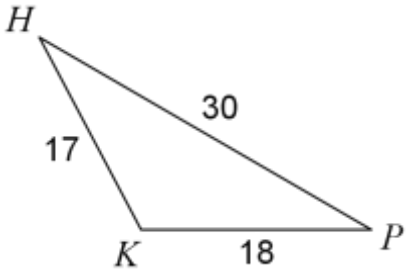

Find the measure of $\angle H$ to the nearest degree.